1.

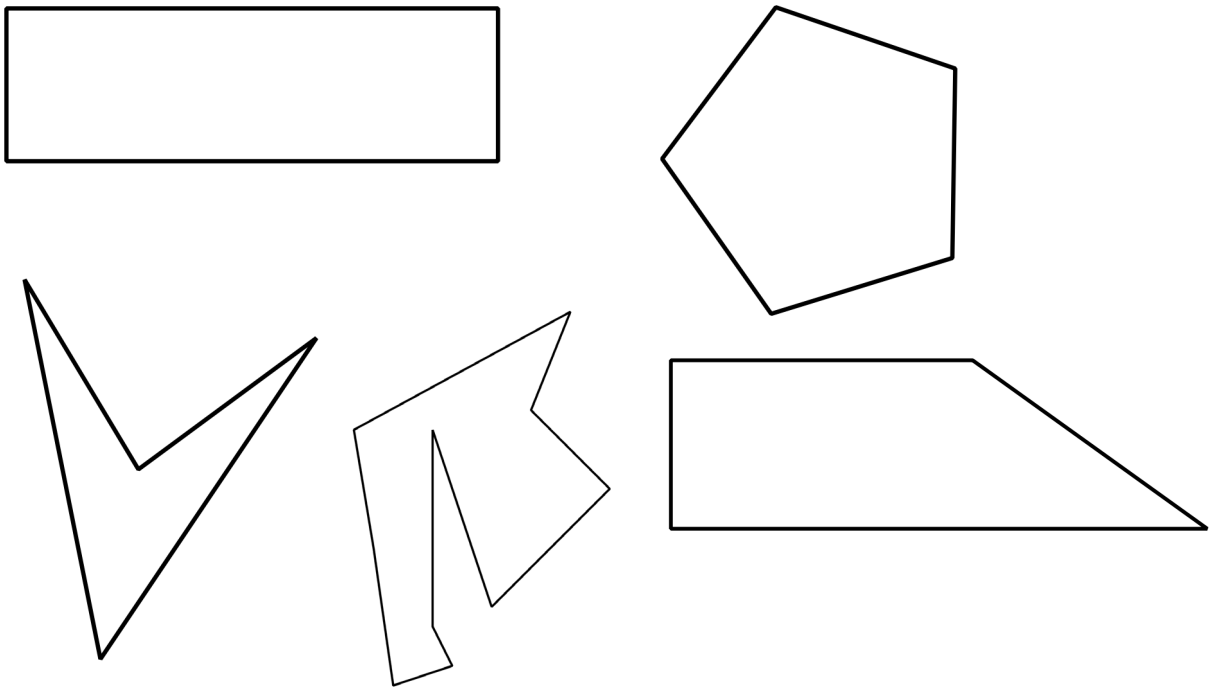

העבירו אלכסון בצורות הבאות:

2.

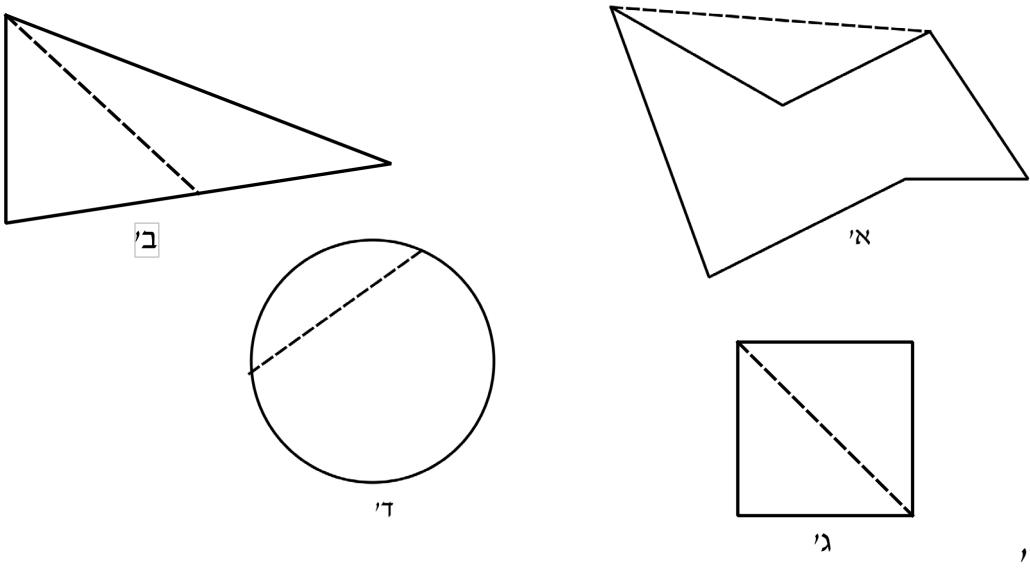

באילו צורות מבין הבאות הקו המסומן הוא לא אלכסון?

א. א'
ב. ב'
ג. ג'
ד. ד'

© כל הזכויות שמורות לניב רווח בע"מ.
אין להעתיק או להפיץ עמוד זה בשום אמצעי ואין ללמד עמוד זה או חלק ממנו בשום מקום ובשום צורה ללא קבלת אישור בכתב מאת ניב רווח בע"מ.

3.

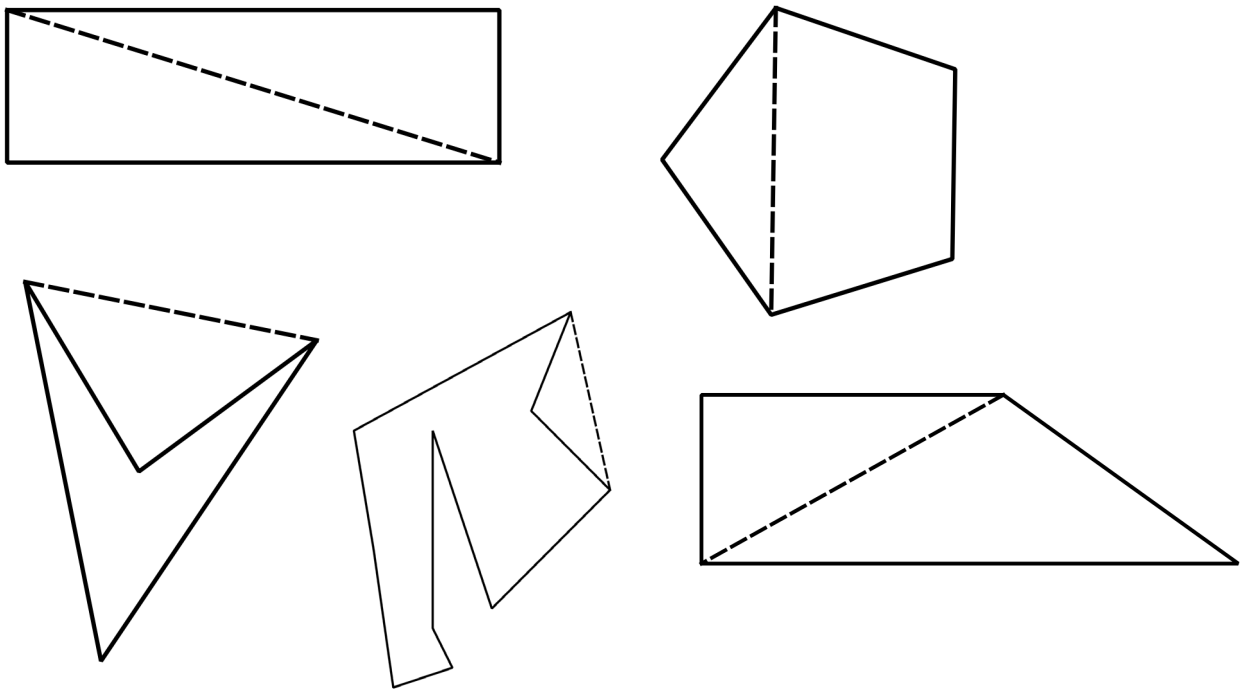

העבירו אלכסון בצורות הבאות:

4.

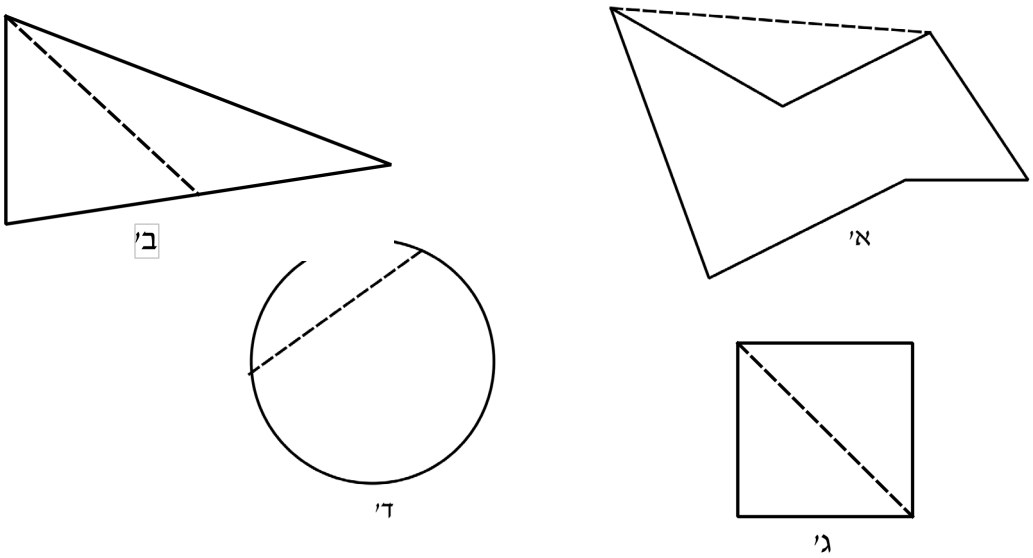

באילו צורות מבין הבאות הקו המסומן הוא לא אלכסון?

א. א'
ב. ב'
ג. ג'
ד. ד'

© כל הזכויות שמורות לניב רווח בע"מ.
אין להעתיק או להפיץ עמוד זה בשום אמצעי ואין ללמד עמוד זה או חלק ממנו בשום מקום ובשום צורה ללא קבלת אישור בכתב מאת ניב רווח בע"מ.