מִדִידַת עֲצָמִים

1)

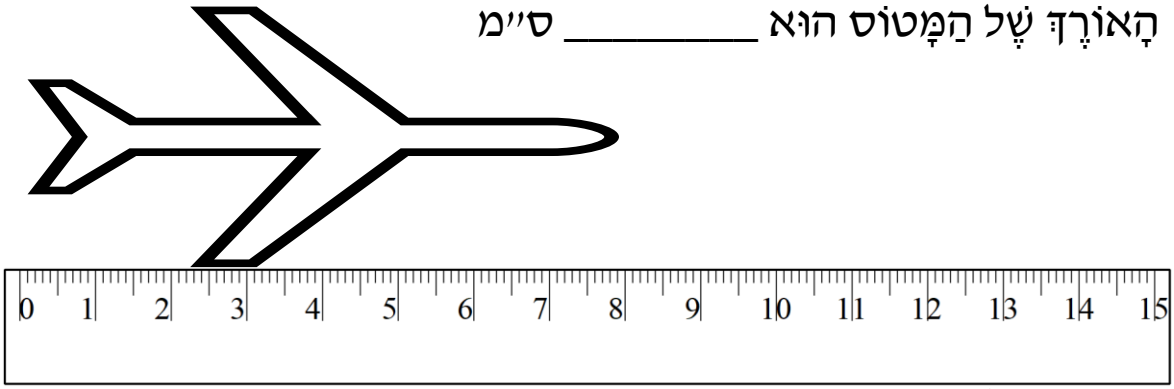

הָאוֹרֶךְ שֶׁל הַמָּטוֹס הוּא _____ ס"מ

2)

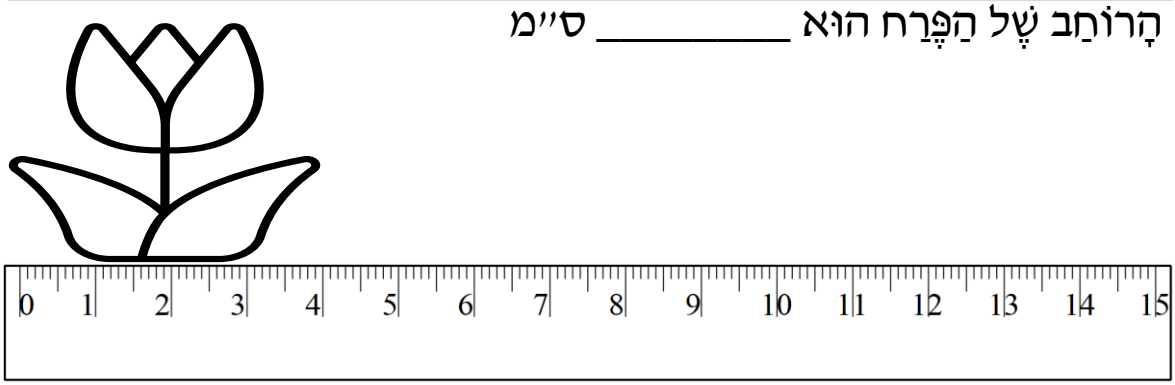

הָרוֹחַב שֶׁל הַפֶּרַח הוּא _____ ס"מ

3)

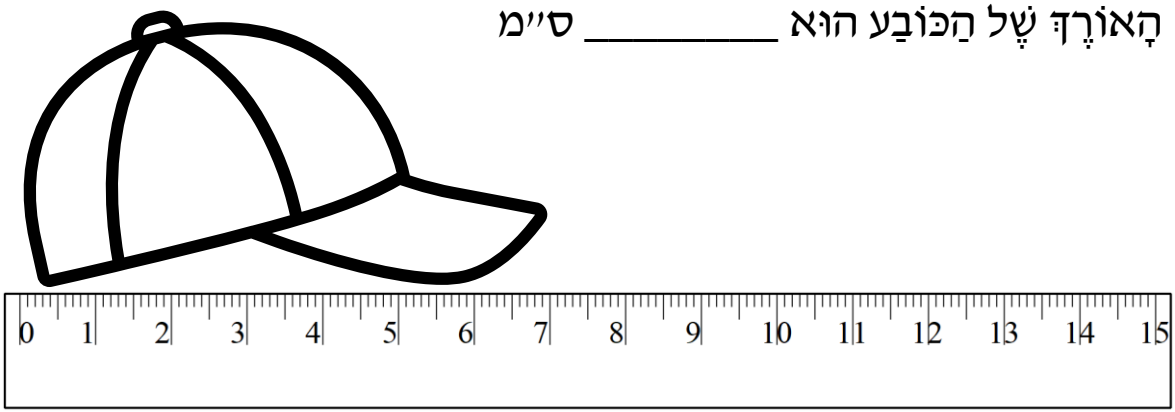

הָאוֹרֶךְ שֶׁל הַכּוֹבַע הוּא _____ ס"מ

4)

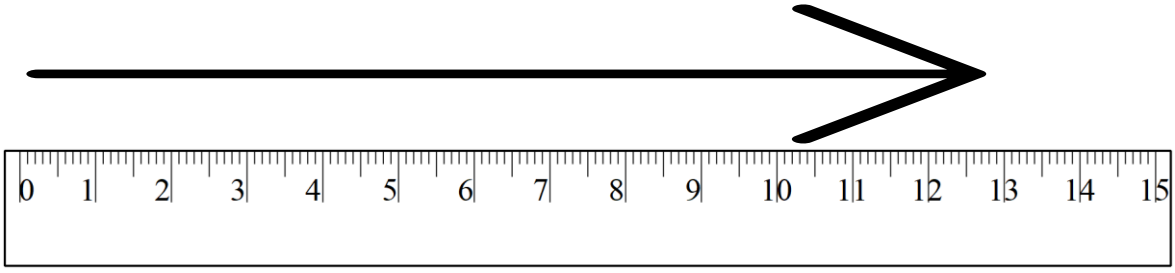

הָאוֹרֶךְ שֶׁל הַחֵץ הוּא _____ ס"מ

© כל הזכויות שמורות לניב רווח בע"מ.

אין להעתיק או להפיץ עמוד זה בשום אמצעי ואין ללמד עמוד זה או חלק ממנו בשום מקום ובשום צורה ללא קבלת אישור בכתב מאת ניב רווח בע"מ.

תְּשׁוּבוֹת

5)

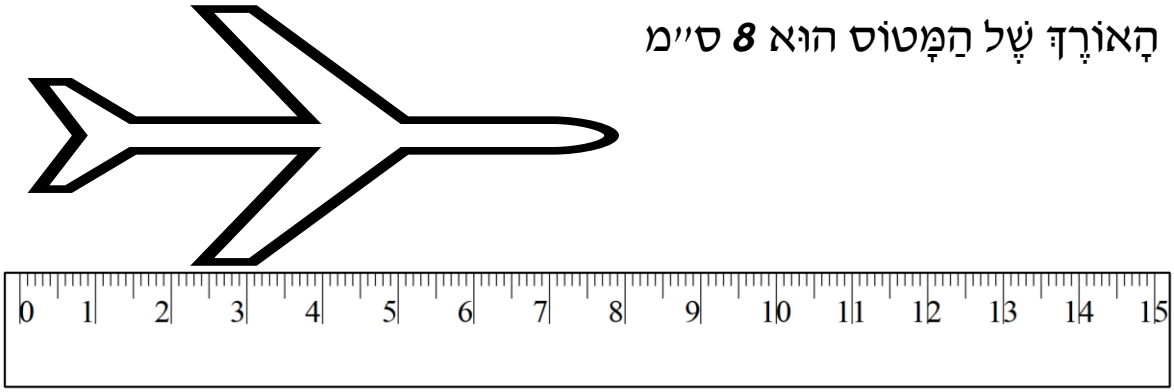

הָאוֹרֶךְ שֶׁל הַמָּטוֹס הוּא **8** ס״מ

6)

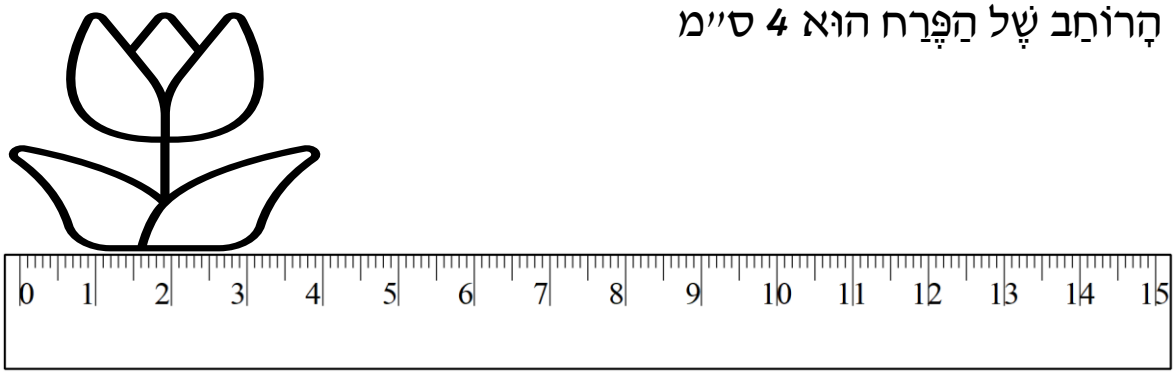

הָרוֹחַב שֶׁל הַפֶּרַח הוּא **4** ס״מ

7)

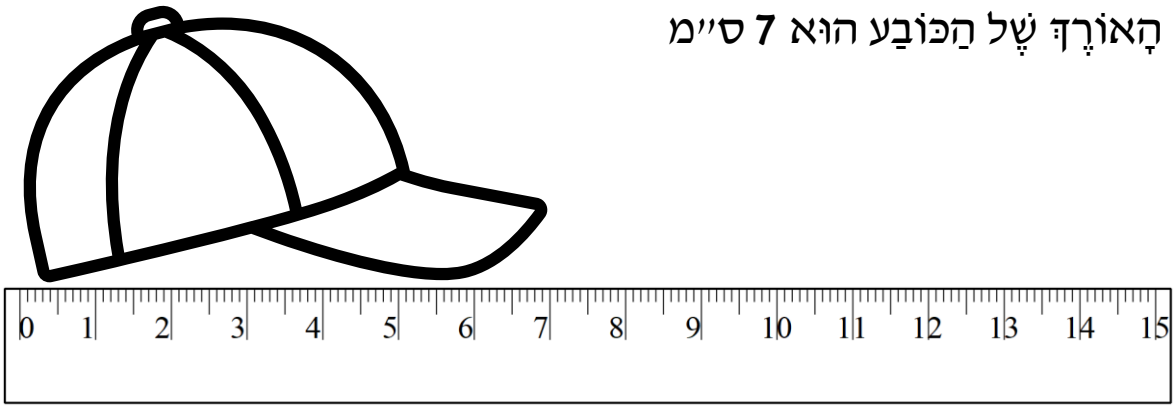

הָאוֹרֶךְ שֶׁל הַכּוֹבַע הוּא **7** ס״מ

8)

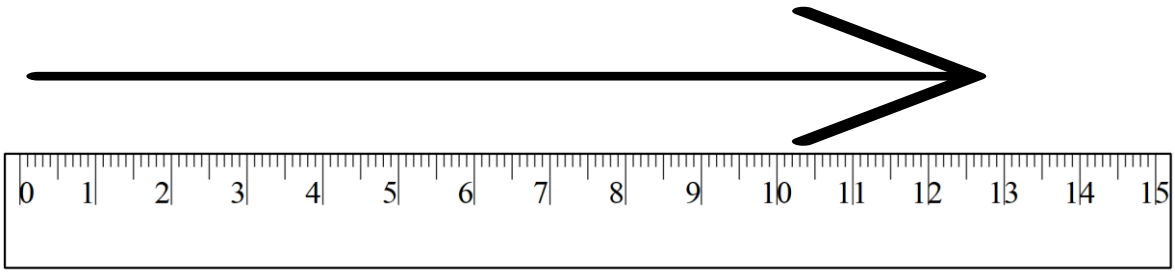

הָאוֹרֶךְ שֶׁל הַחֵץ הוּא **13** ס״מ

© כל הזכויות שמורות לניב רווח בע"מ.

אין להעתיק או להפיץ עמוד זה בשום אמצעי ואין ללמד עמוד זה או חלק ממנו בשום מקום ובשום צורה ללא קבלת אישור בכתב מאת ניב רווח בע"מ.