הַשְׁלִימוּ אֶת יָשָׁר הַמִּסְפָּרִים :

.1 0 1 3 5

.2 3 4 5 6

.3 4 5 7 9

.4 15 16 17 19

.5 7 8 9 10 11 14

.6 10 11 12 13 15 16

.7 0 1 3 4 5 7

.8 12 14 15 17 18

.9 13 14 15 16 17 19

.10 10 12 13 14 15

.11 1 2 3 4 5 7 8 10

.12 13 14 15 17 18 20

© כל הזכויות שמורות לניב רווח בע"מ.

אין להעתיק או להפיץ עמוד זה בשום אמצעי ואין ללמד עמוד זה או חלק ממנו בשום מקום ובשום צורה ללא קבלת אישור בכתב מאת ניב רווח בע"מ.

תְּשׁוּבוֹת

.1 0 1 2 3 4 5

.2 2 3 4 5 6

.3 4 5 6 7 8 9

.4 15 16 17 18 19 20

.5 7 8 9 10 11 12 13 14

.6 9 10 11 12 13 14 15 16

.7 0 1 2 3 4 5 6 7

.8 12 13 14 15 16 17 18

.9 13 14 15 16 17 18 19

.10 10 11 12 13 14 15

.11 0 1 2 3 4 5 6 7 8 9 10

.12 13 14 15 16 17 18 19 20

© כל הזכויות שמורות לניב רווח בע"מ.

אין להעתיק או להפיץ עמוד זה בשום אמצעי ואין ללמד עמוד זה או חלק ממנו בשום מקום ובשום צורה ללא קבלת אישור בכתב מאת ניב רווח בע"מ.